ARAB REPUBLIC OF EGYPT
Ministry of Education
General Secondary Certificate Examination, ٢٠١٢
[For the First and Second Stages – First Session]
Geology & Environmental Sciences **Time: ٣ Hours**

الجيولوجيا والعلوم البيئية [باللغة الإنجليزية]

تنبيه مهم : ١- يسلم الطالب ورقة امتحانية باللغة العربية مع الورقة المترجمة . 【 الأسئلة فى أربع صفحات 】
٢- الإجابات المكررة عن أسئلة الاختيار من متعدد و الصواب و الخطأ لن تقدر و يتم تقدير الإجابة الأولى فقط .

Answer only (FIVE) questions of the following:

First question: **[10 marks]**

A) Select the correct answer for each of the following and then write it in your answer sheet:

١- Limestone is formed mostly of a single mineral named ..... .
a) halite **b)** calcite **c)** hematite **d)** gypsum

٢- Apatite can be used to scratch ..... .
a) quartz **b)** talc **c)** topaz **d)** diamond

٣- Benefit of the elements found in dead organisms is possible through ..... organisms.
a) producer **b)** decomposer **c)** consumer **d)** parasitical

٤- Each of the following is considered as a method of treatment to stop the resources depletion problem with the exception of using ..... .
a) irrigation by using dripping **b)** solar energy
c) synthetic fibers **d)** chemical fertilizers

B) Compare between each pair of the following:

١- Deposits of saline water lakes and deposits of fresh water lakes.
٢- X-rays and Laser rays.

C) 1- Look at the given sketches and write the name of each sketch:

A)
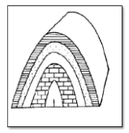
B)
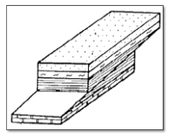
C)
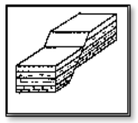
D)
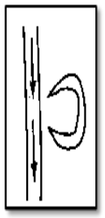
E)
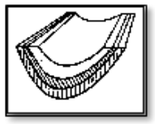
F)
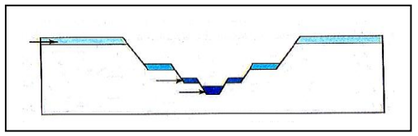

【 بقية الأسئلة فى الصفحة الثانية 】

٢- "Natural cycles favour the continuity of life on the earth", in the concept of this statement, explain the nitrogen cycle in nature.

Second question: **[10 marks]**

A) Write the scientific term for each of the following statements:

١- Hydrocarbon compound results from the incomplete combustion of thick and heavy oil components which is found in coal tar, smoke of cigarettes, and it causes cancer.
٢- A science deals with all operations which permit to gain information on something, that has no direct contact between it and the system which gets such information.
٣- The relation between the light period which the plant is subjected to the period of darkness that follows sequentially every 24 hours.
٤- The plane which divides the fold into two equal and identical parts.

B) 1- Mention four evidences indicating the occurrence of earth's movements.
2- What are the biological contents and lithologic characteristics of Triassic Period?

C) What happens in the following cases... ?

1- Depletion of nitrate salts and phosphate salts in the surface water of the seas.
2- Increasing of temperature in the surrounding medium of molluscs and insects.

Third question: **[10 marks]**

A) Rewrite the following statements after correcting the underlined words:

1- Formation of caves in limestones is considered a feature for **aggradation action of ground water**.
2- **Cretaceous period** is characterized by numerous species of cephalopods.
٣- **Charles Lyll** was the first scientist who related between the three kinds of rocks in one cycle known as the rock cycle.
٤- Increasing of concentration of **sulphur oxides** in the atmosphere leads to the global warming phenomenon.

B) 1- Mention the textural characteristics for the plutonic igneous rocks and the intrusive igneous rocks.
2- Explain how sand dunes are formed.
3- What are the roles of geologic studies in searching for the building materials?

C) 1- What are the affecting factors for flourishing the agricultural production?
2- Illustrate the effects of pesticides on human health.

【 بقية الأسئلة فى الصفحة الثالثة 】

Fourth question: **[10 marks]**

A) Justify each of the following:

١- Increasing salinity degree in the Red Sea and the Arabian Gulf.
٢- Petroleum is not only a source for energy.
٣- The oceanic crust is continuously renewable.
٤- Reasons for nomenclature Phanerozoic Eon with this name.

B) Clarify the differences between each pair of the following:

١- Temporary vegetation and permanent vegetation.
٢- Sandstone and mudstone.
٣- Primary treatment and secondary treatment of sewage water.

C) 1- What is meant by Kerogen?
2- Write on the remote sensing steps.

Fifth question: **[10 marks]**

A) According to your study of minerals and rocks, assign the mineral name or rock name that is characterized by the following properties:

١- A mineral disperses the incident light ray into red and violet colours.
٢- Chemical sedimentary rock which chemical composition is hydrous calcium sulphate.
٣- A volcanic igneous rock equivalent to granite, rich in cavities and is used in domestic purposes.
٤- A metamorphic rock shows foliation due to the parallel arrangement of mica crystals in one direction.

B) 1- "Deposition in seas happens at different depths, each depth has its characteristic sediments ". Mention the zones of deposition (without explanation) and define the zone in which spits are formed.
2-

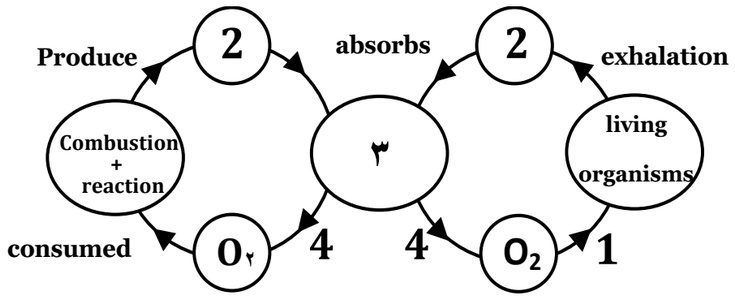

Write the label for each number in the given sketches:

【 بقية الأسئلة فى الصفحة الرابعة 】

C) Choose the correct sentence from (B) to match with those of (A) and then write the complete phrase:

(A)	(B)
١- Decreasing of living organisms in environment ٢- Chemical weapons ٣- Depletion of minerals ٤- Eyesight pollution	**a)** possibly overcome by recycling **b)** caused due to deformation of beauty of nature and neglecting cleanliness. **c)** contain the poison of some germs or the germs themselves. **d)** is the result of nearby several TV and radio stations and the high pressure cables. **e)** leads to disturbance of ecosystem. **f)** substances or compounds that cause harm or death to those who touch them or inhale them.

Sixth question: **[10 marks]**

A) What are the results of each of the following?

١- Ascending of the highly viscous magma through a narrow opening in the rock beds.
٢- Drying of lakes and erecting dams to control the river water, as happened in Delta and the Upper Nile.
٣- The regular grazing in the trees and shrubs areas.
٤- The continuous use of the upper layer of soil (mud) in making bricks.

B) 1- Show how we can make use of Maghara coal mine.
2- Arrange the following Epochs and Periods from the youngest to the oldest; (Paleocene - Ordovician - Miocene - Permian).
3- Why is the streak of the mineral considered a characteristic property for identification of minerals?

C) "Earthquakes cause severe destruction to the villages and cities in diversed areas of the world ".
١- Mention two types of earthquakes and the cause of each type.
٢- What are the pollutants that cause deficiency in the quantity of dissolved oxygen in water?

【 انتهت الأسئلة 】